Name: _____ Date: _____

Types of Angles 2

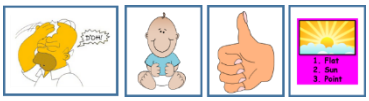

L.O.- To identify types of angles

What type of angle? obtuse acute right angle

1)

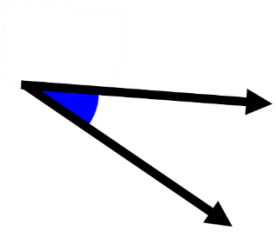

_____

2)

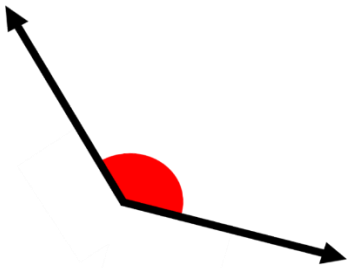

_____

3)

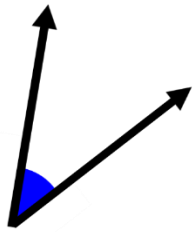

_____

4)

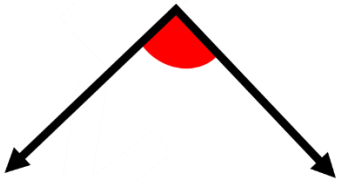

_____

5)

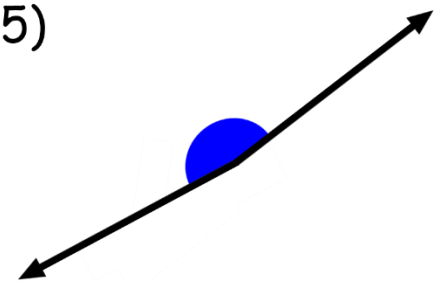

_____

6)

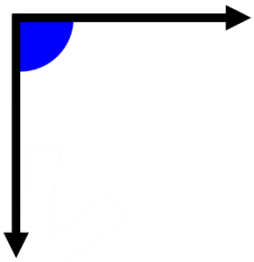

_____

7)

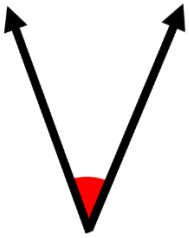

_____

8)

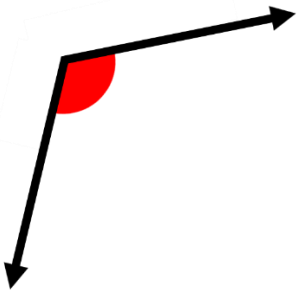

_____

© 2016 Teaching Alive